NAME:

Math PATHWAYS & PITFALLS

Math Words

cross off

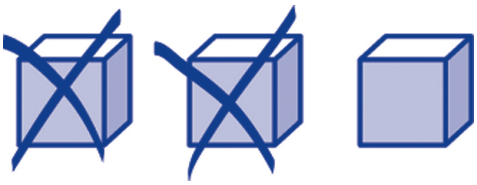

are left

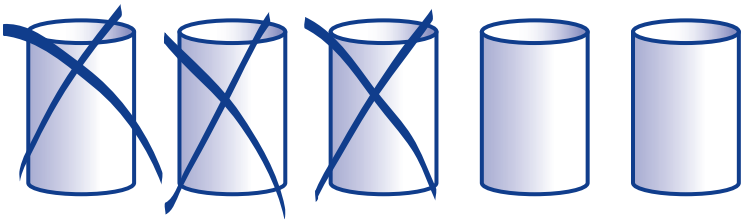

© WestEd. All rights reserved.

NAME:

Starter Problem

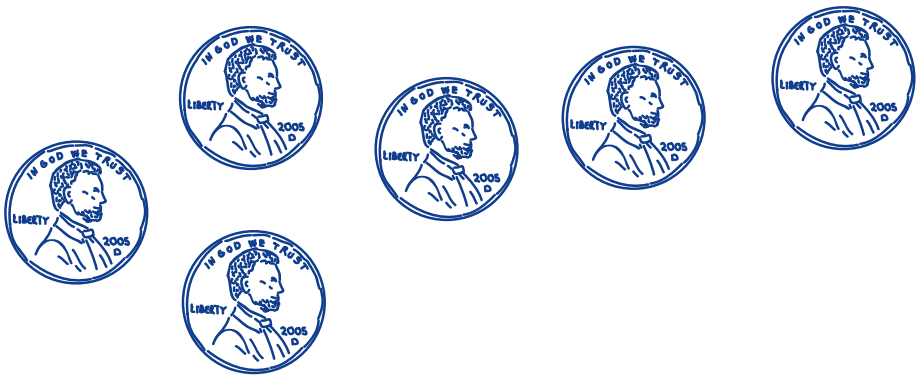

Cross off 4 pennies. How many are left?

Student Thinking

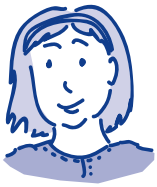

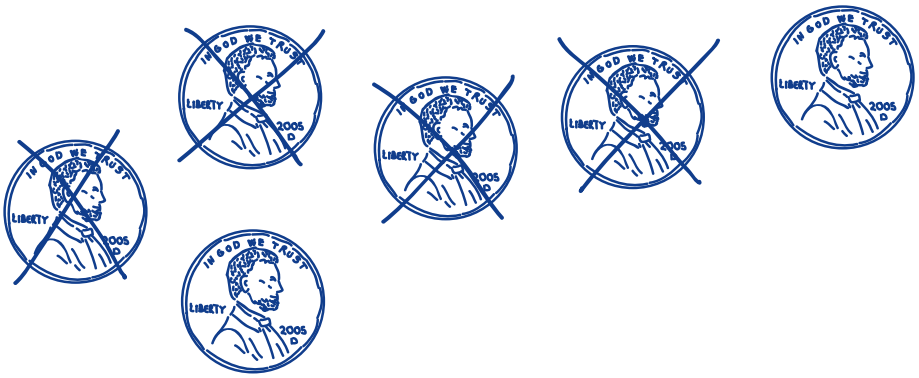

Bea

I crossed off 4 pennies.
2 pennies are left to spend.

© WestEd. All rights reserved.

Cross Off 4

NAME:

Our Turn

Cross off 4 pennies.

1.

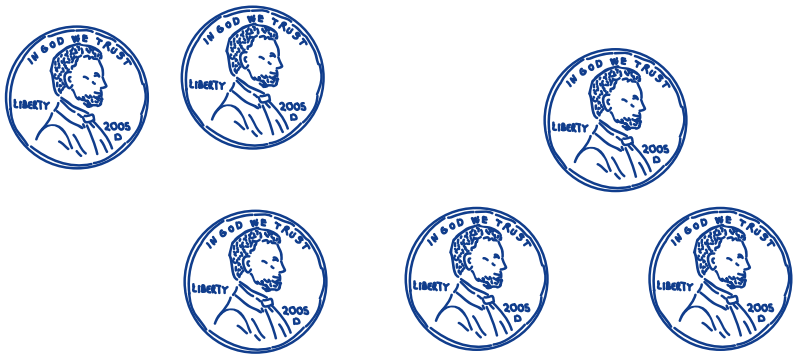

2.

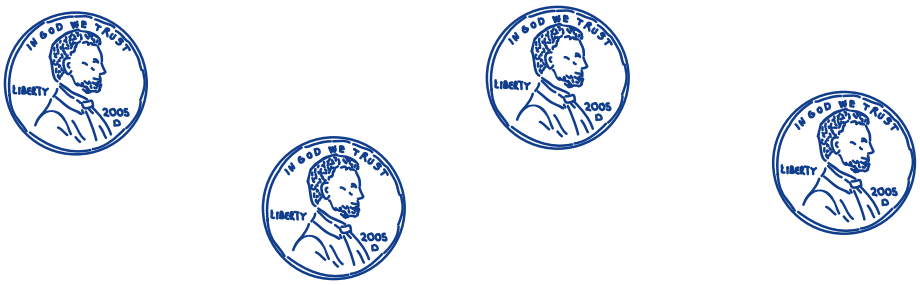

3.

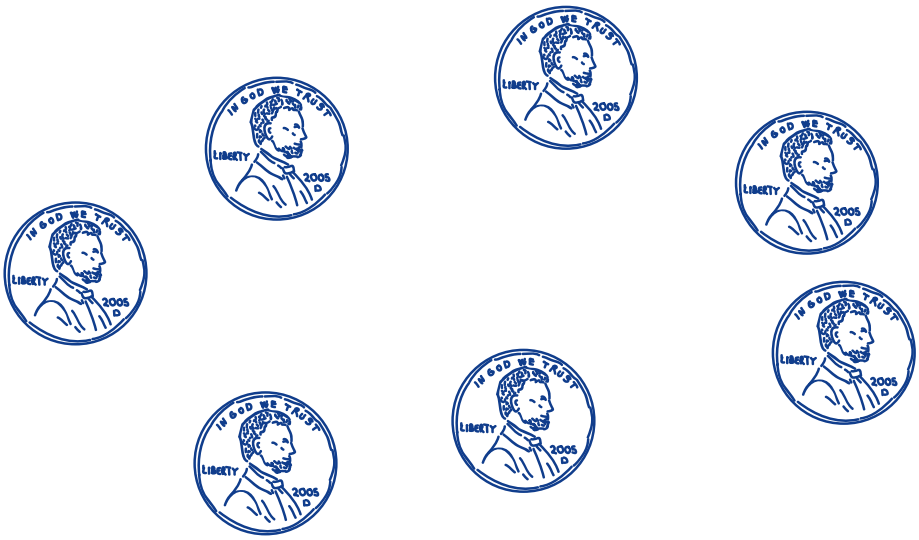

© WestEd. All rights reserved.

NAME:

Mini Lesson

Cross off 4.

1.

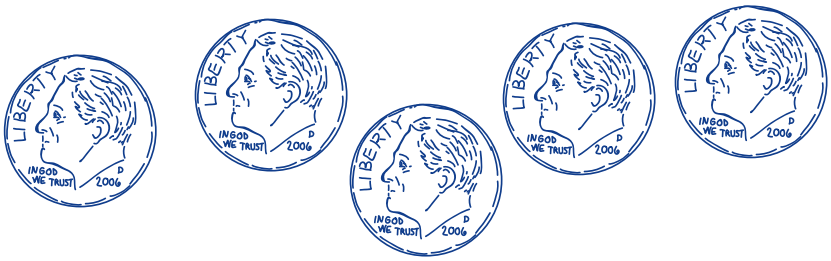

2.

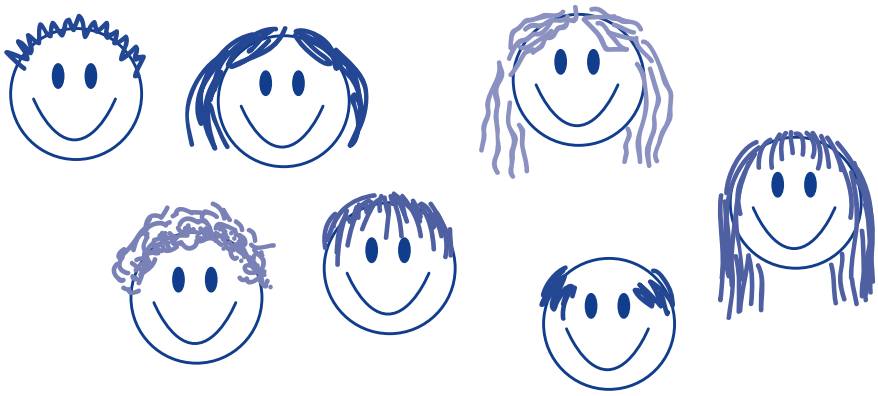

3.

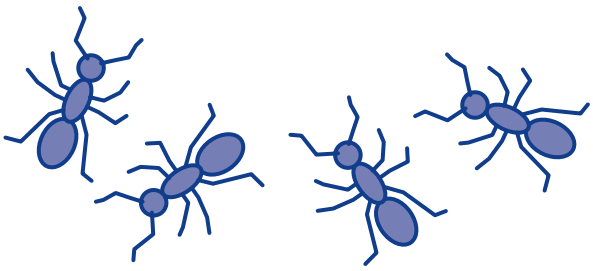

© WestEd. All rights reserved.